REVIEW QUESTIONS

Chapter 22

1. Name each alcohol shown below, using the IUPAC system:

a) 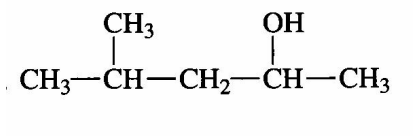

_____

b) 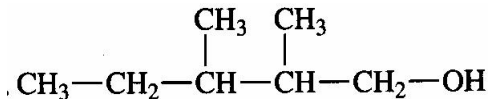

_____

c) 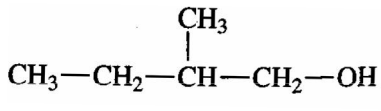

_____

d) 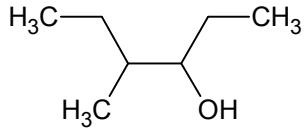

_____

2. Classify each as primary, secondary or tertiary alcohols.

a) 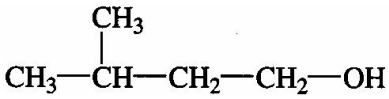

_____

b) 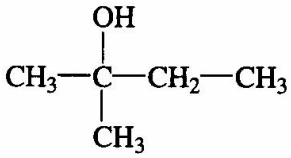

_____

c) 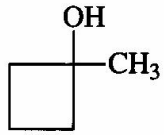

_____

d) 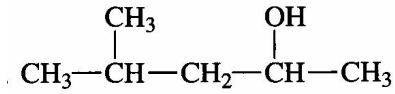

_____

3. Complete each of the reactions shown below. If reactions produce more than one isomer, draw structure for each isomer and indicate which is the major product.

a) $CH_3—CH_2—CH_2—CH_2—OH \xrightarrow[\text{Heat}]{H^+}$

b) $CH_3—CH_2—\underset{}{\overset{OH}{\overset{|}{C}}}H—CH_2—CH_3 \xrightarrow[\text{Heat}]{H^+}$

c) $CH_3—CH_2—\overset{OH}{\overset{|}{C}}H—CH_3 \xrightarrow{[O]}$

d) $CH_3—\overset{CH_3}{\overset{|}{C}}H—CH_2—CH_2—OH \xrightarrow{[O]}$

e) $CH_3—CH_2—\overset{OH}{\overset{|}{\underset{CH_3}{\underset{|}{C}}}}—CH_3 \xrightarrow{[O]}$

f) $CH_3—CH_2—\overset{OH}{\overset{|}{C}}H—CH_3 \xrightarrow[\text{Heat}]{H^+}$